

Spatial Reasoning – Hidden Shapes - Choose the option that contains the hidden shape shown below. It should be the same size and orientation.

Target shape:

a)

b)

c)

d)

e)

Target shape:

a)

b)

c)

d)

e)

Target shape:

a)

b)

c)

d)

e)

Target shape:

a)


b)


c)

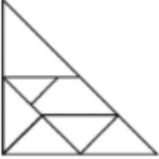
d)


e)

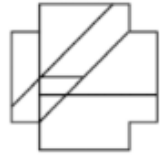
Answers

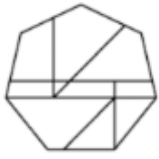
Target shape: 


a) 


b) 


c) 


d) 


e) 


Target shape: 


a) 


b) 


c) 


d) 


e) 


Target shape: 


a) 


b) 


c) 


d) 


e) 

Target shape: 

a) 

b) 

c) 

d) 

e) 