Maths – Symmetry

Olu draws a triangle. The triangle has three lines of symmetry.

What type of triangle has Olu drawn?

- a) A scalene triangle
- b) A right-angled triangle
- c) An equilateral triangle
- d) A triangle with an obtuse angle
- e) An isosceles triangle

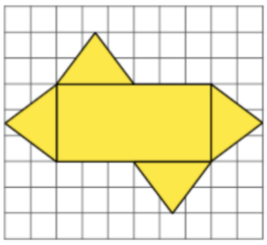

A shape is made on a grid from a rectangle and 4 triangles, as shown.

How many lines of symmetry does the shape have?

- a) 2
- b) 0
- c) 1
- d) 3
- e) 4

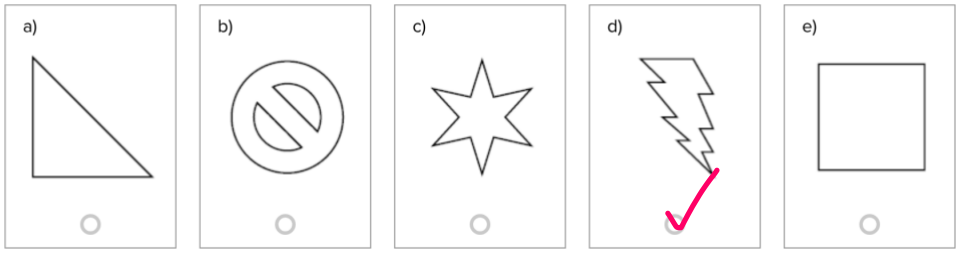

Which of the following shapes has no lines of symmetry?

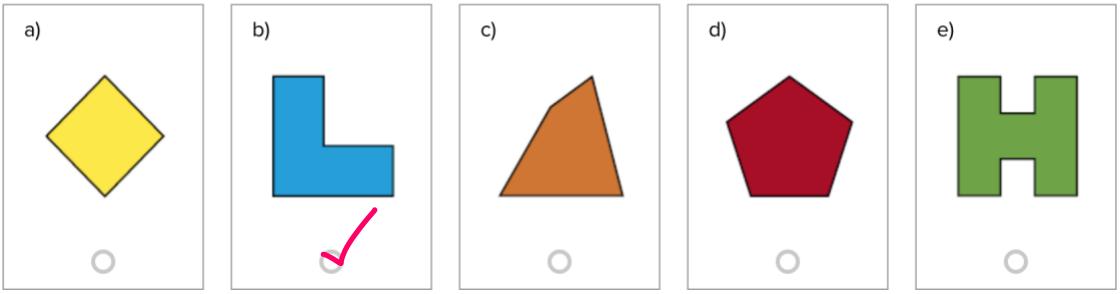

Which of the shapes below has exactly one line of symmetry?

Which one of the following words has a horizontal line of symmetry?

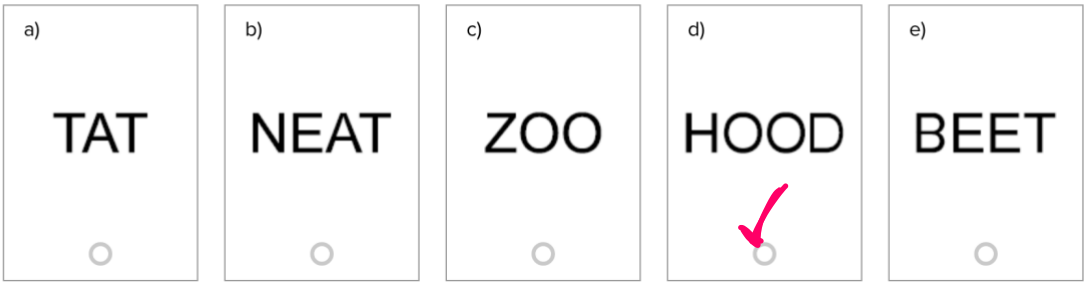

This shape will be reflected in the mirror line.

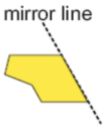

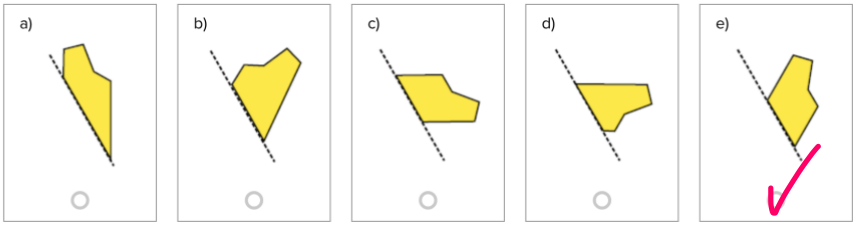

Which of the following options shows the correct reflection?

Verbal Reasoning – Letter Sequence

Choose the pair of letters that continues the sequence in the best way.
Use the alphabet to help you.

A B C D E F G H I J K L M N O P Q R S T U V W X Y Z

ZO YN WL TI PE (____)

- KA
- LY
- KZ
- LZ
- JZ

WO WJ YG CF IG (____)

- QG
- QJ
- OJ
- RF
- OF

DJ FL IK MM RL (____)

- XO
- ZM
- YN
- XN
- ZO

YG VD SA PX MU (____)

- MT
- MR
- JR
- JS
- JT

Non- Verbal Reasoning – Spot the odd one out.

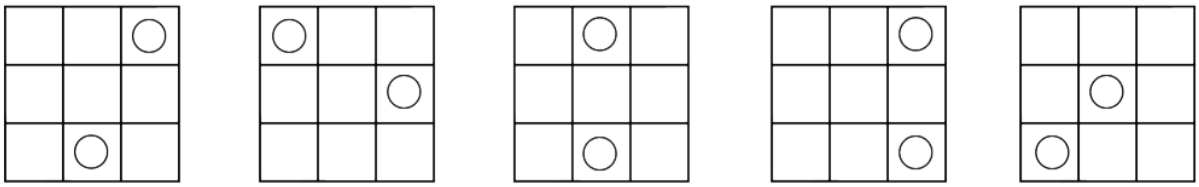

2 next to each other

A B C D E

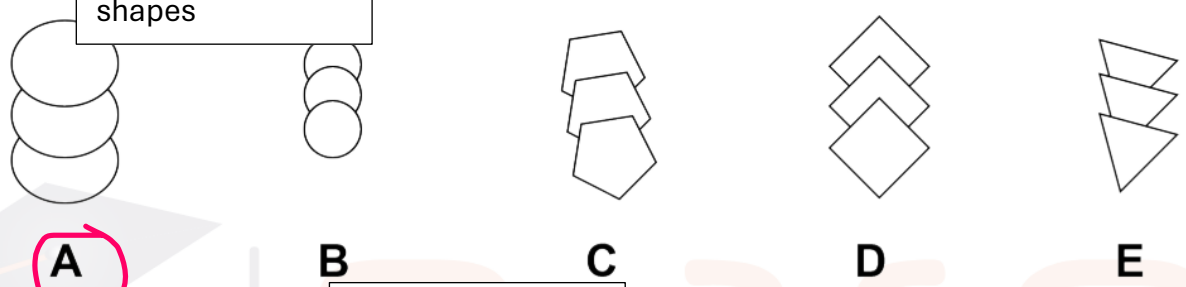

Order of the shapes

A B C D E

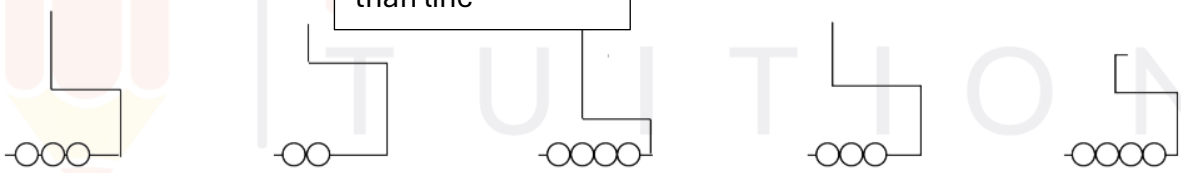

Not 1 less circle than line

A B C D E

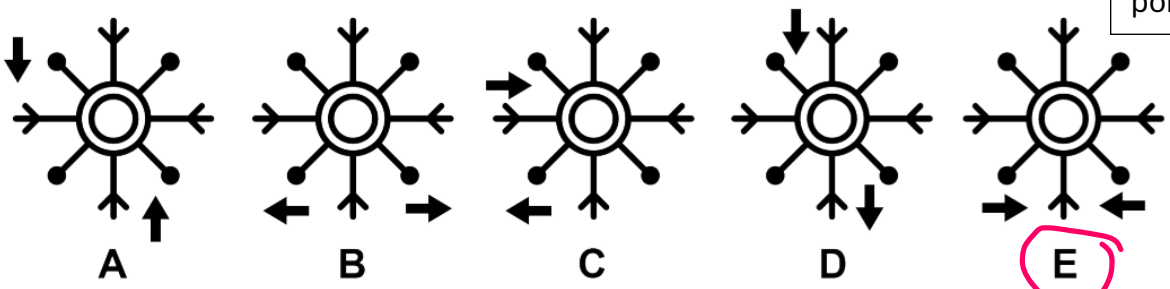

Arrows not pointing opposite

A B C D E

English – Spot the spelling mistake. If not mistake write N

We were all very happey that our friend had come home safely.

A B C D

Surely it was time for the theives to make their quick getaway.

A B C D

We all beleived that our exam results in the summer would be a vast improvement.

A B C D

My parents didn't want to condone my behaviour, so they became angry

A B C D

N